Name _____ **Date** _____ **Period** ____

Math Homework 2-1 and 2-2

1.

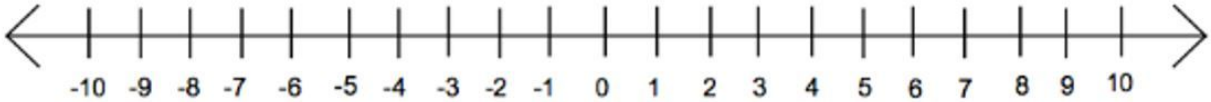

Use the number line to find the sum of the following numbers represented on integer cards, being sure to show all your steps:

8	−5	−7	3

Sum = _____

Name _____ **Date** _____ **Period** ____

Math Homework 2-1 and 2-2

1.

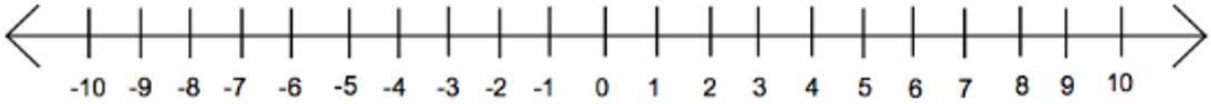

Use the number line to find the sum of the following numbers represented on integer cards, being sure to show all your steps:

8	−5	−7	3

Sum = _____

2. You have the cards -3, 1, and 5 in your hand.

a.

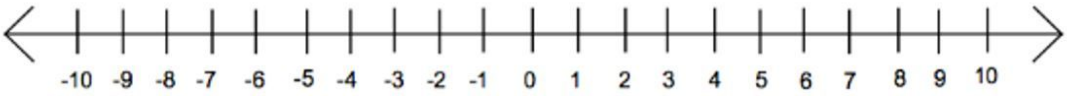

What is the sum of these three cards? Show your work on the number line.

b. What card would you need to draw to get 0? How do you know?

3.

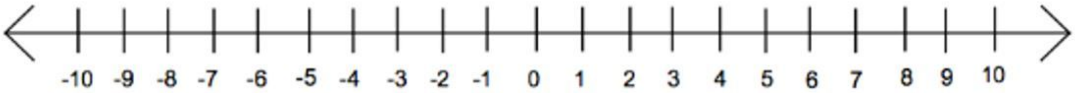

Find the sum, showing your work on the number line:

a. $-7 + 5 =$

b. $5 + (-7) =$

2. You have the cards -3, 1, and 5 in your hand.

c.

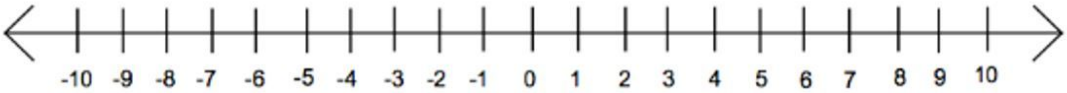

What is the sum of these three cards? Show your work on the number line.

d. What card would you need to draw to get 0? How do you know?

3. Find the sum, showing your work on the number line:

b. $-7 + 5 =$

b. $5 + (-7) =$